OKUL ÖNCESİ MATEMATİK ETKİNLİĞİ

Aşağıdaki tabloda meyvelerin yerlerine gelmesi gereken rakamları yazınız.

1	2	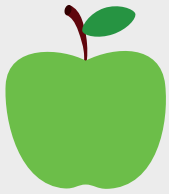	4
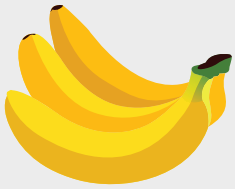	6	7	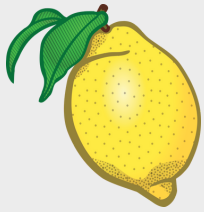
9	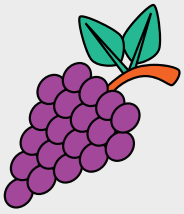	11	12

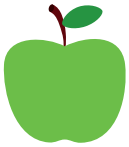 = 3

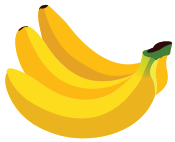 =

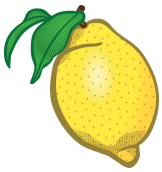 =

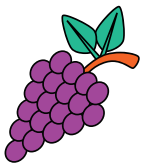 =

MENTALUP
EĞİTİCİ ZEKA OYUNU